Free

أوراق عمل رياضيات
مقارنة الأعداد .. أكبر وأصغر

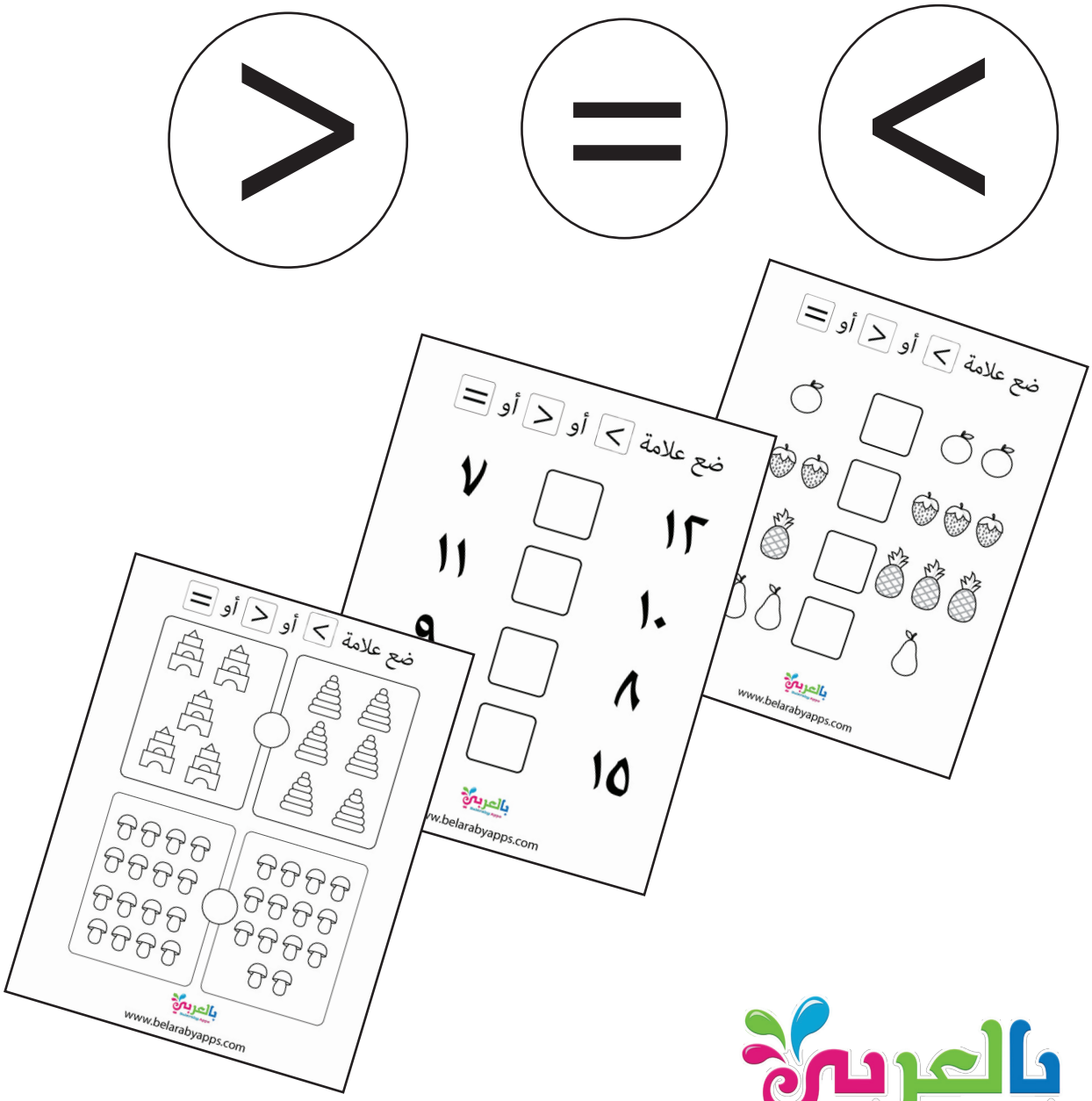

Belaraby Apps

www.belarabyapps.com

ضع علامة < أو > أو =

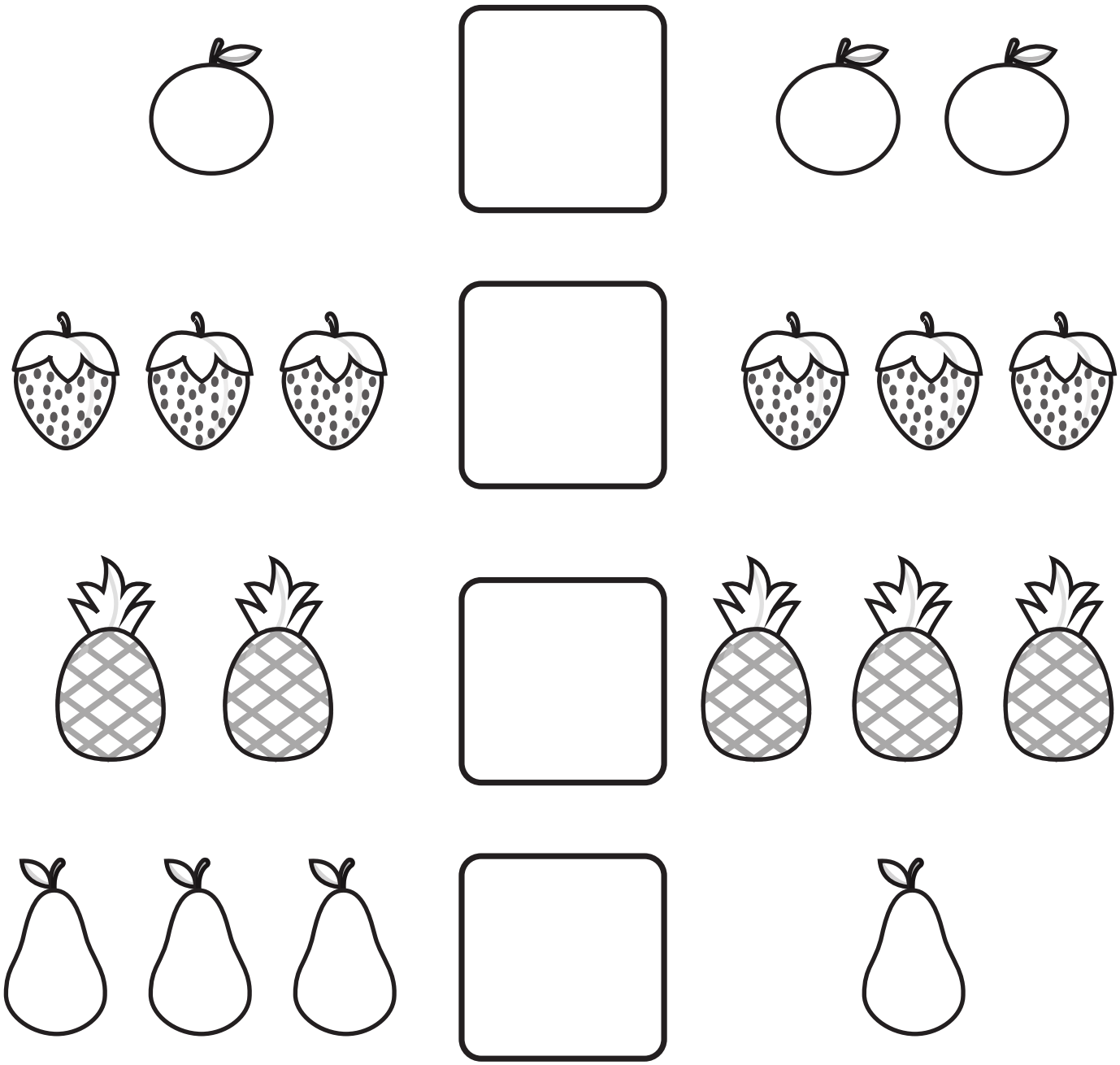

بالعربي
Belaraby Apps
www.belarabyapps.com

ضع علامة < أو > أو =

1	☐	3
5	☐	2
4	☐	4
6	☐	5

بالعربي
Belaraby Apps
www.belarabyapps.com

ضع علامة > أو < أو =

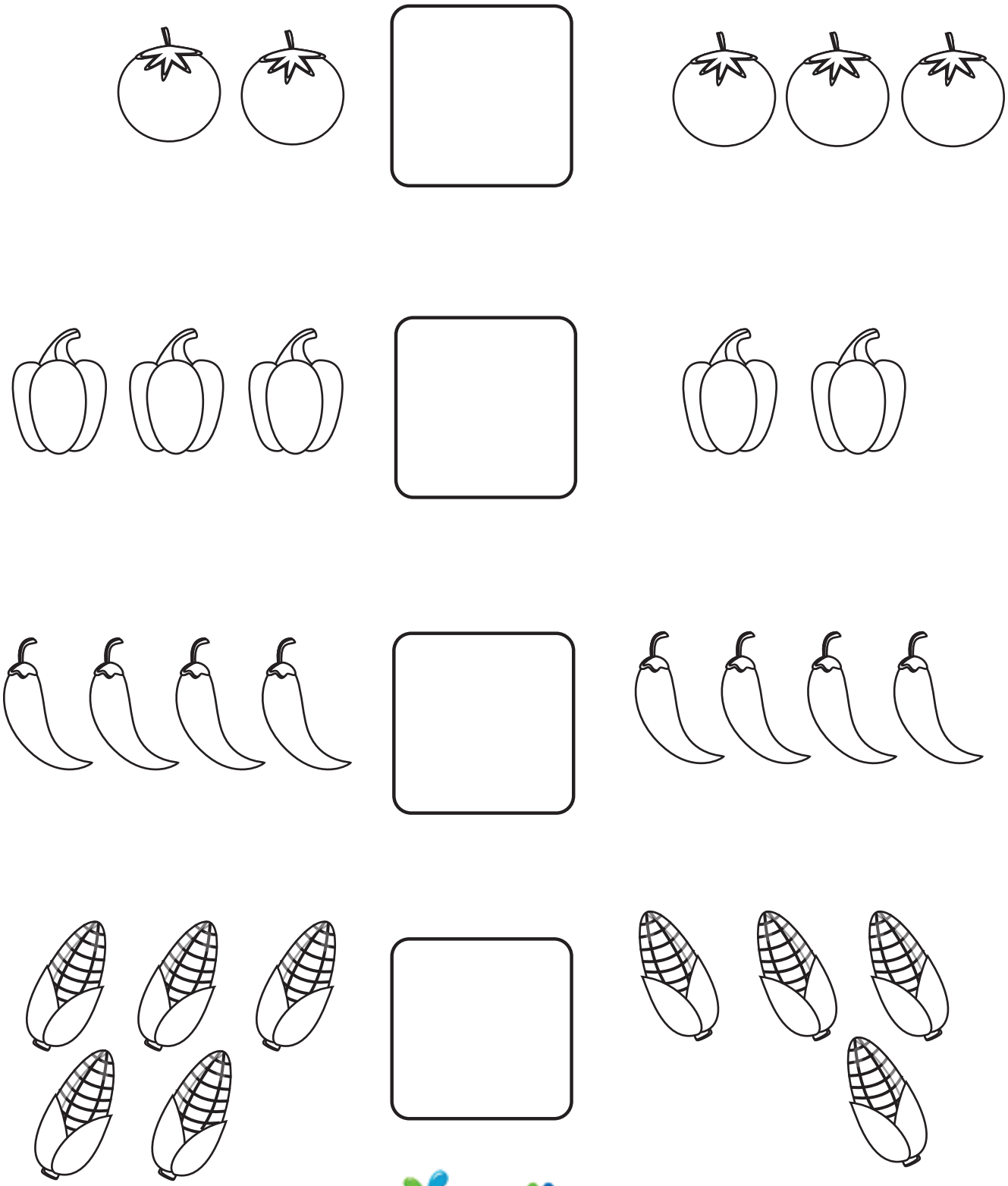

بالعربي
Belaraby Apps
www.belarabyapps.com

ضع علامة < أو > أو =

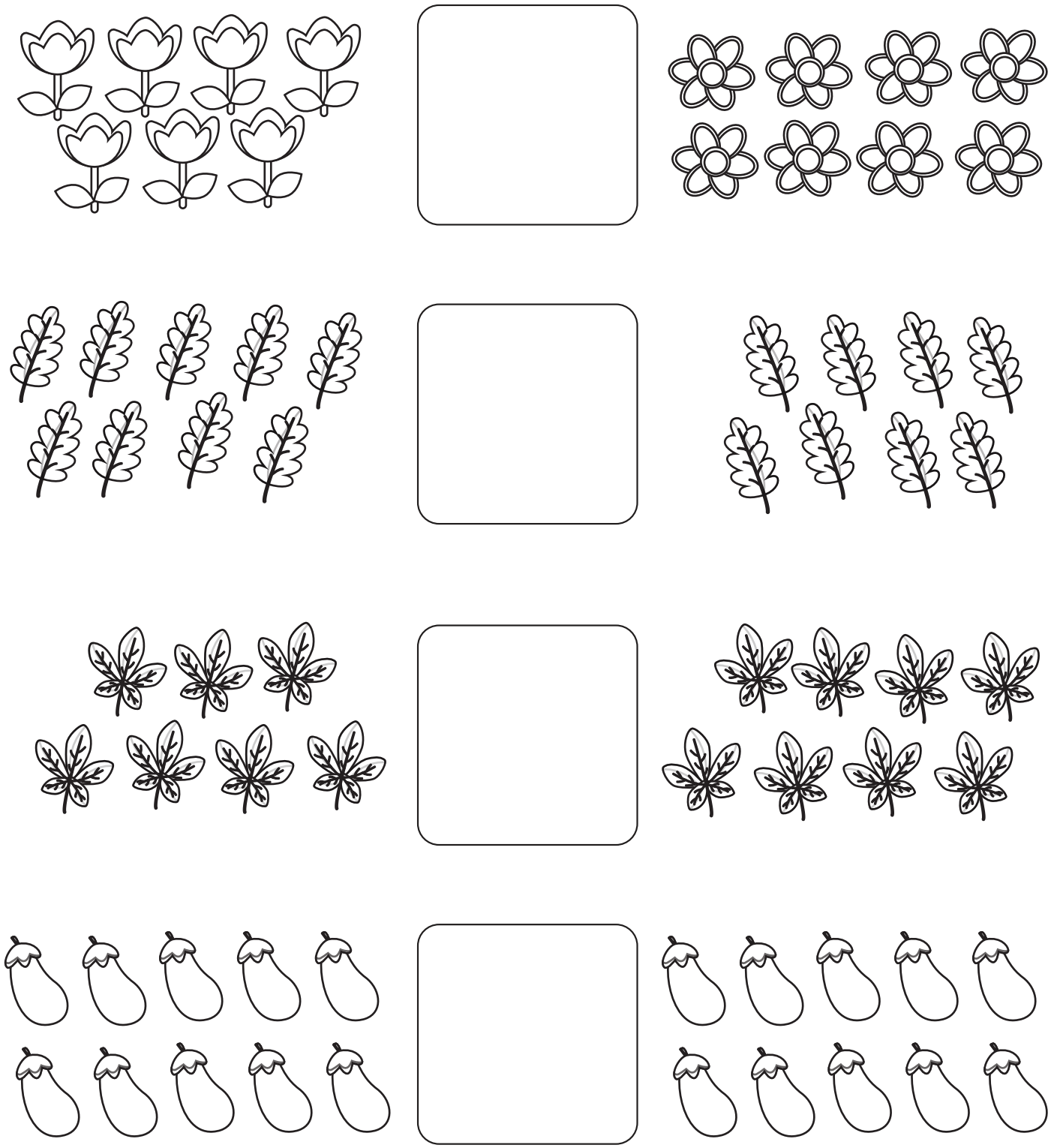

بالعربي
Belaraby Apps
www.belarabyapps.com

ضع علامة < أو > أو =

12	☐	7
10	☐	11
8	☐	9
15	☐	15

بالعربي
Belaraby Apps
www.belarabyapps.com

ضع علامة > أو < أو =

1+2	☐	6
5	☐	2+3
5+1	☐	7
9	☐	4+6

بالعربي
Belaraby Apps
www.belarabyapps.com

ضع علامة < أو > أو =

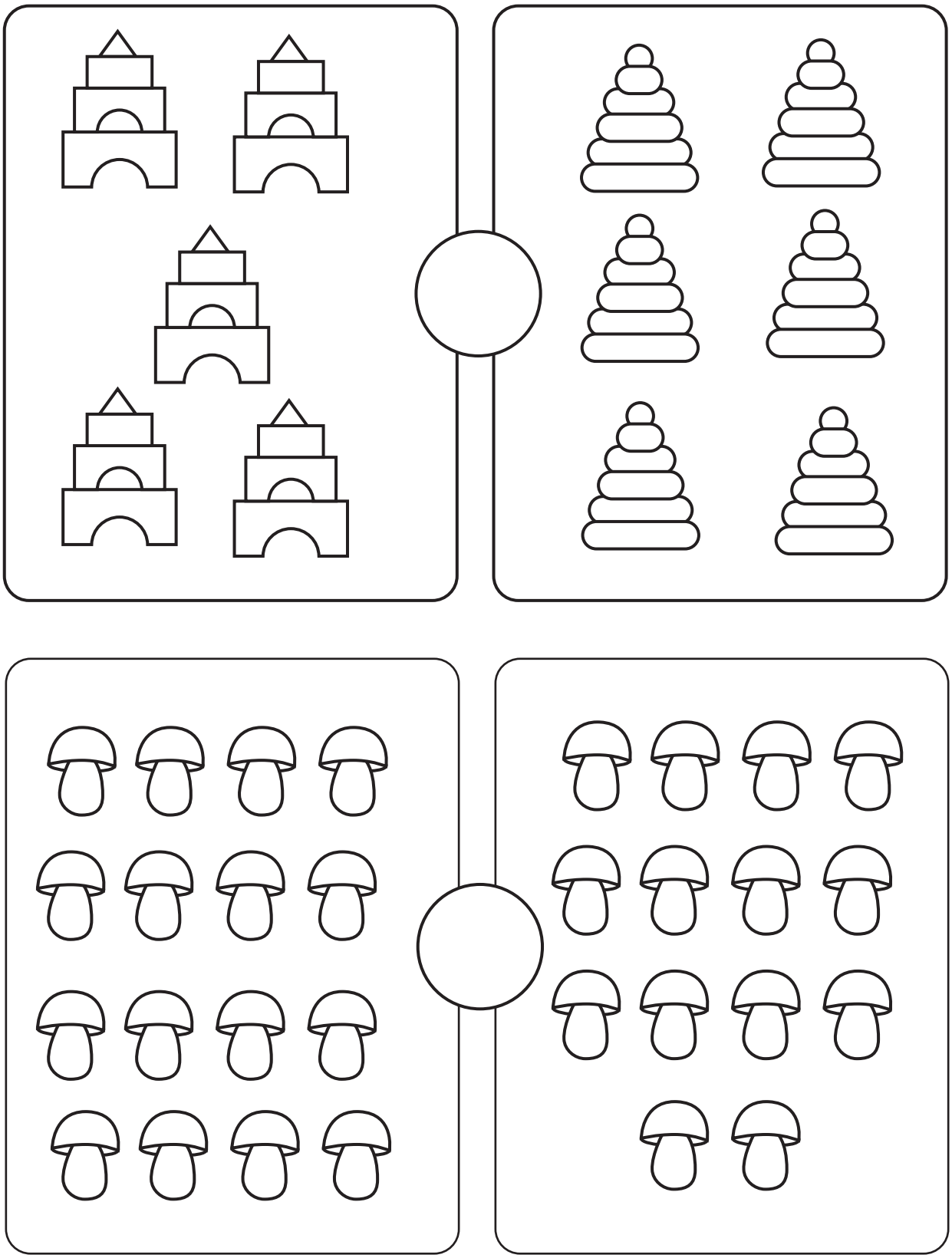

بالعربي
Belaraby Apps
www.belarabyapps.com

اختر الأجابة الصحيحة بوضع ✔

9 <

○ 10 ○ 8 ○ 19

ضع علامة < أو > أو =

20 ○ 15 8 ○ 4+6

16 ○ 61 4+5 ○ 9

ضع دائرة حول العدد الأصغر

50 12 13 31

ضع دائرة حول العدد الأكبر

41 24 7 17

بالعربي
Belaraby Apps
www.belarabyapps.com

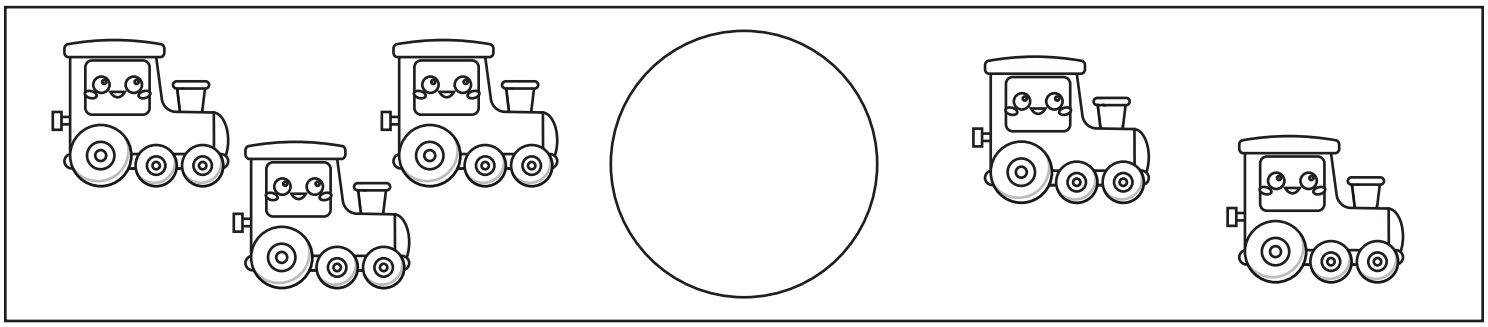

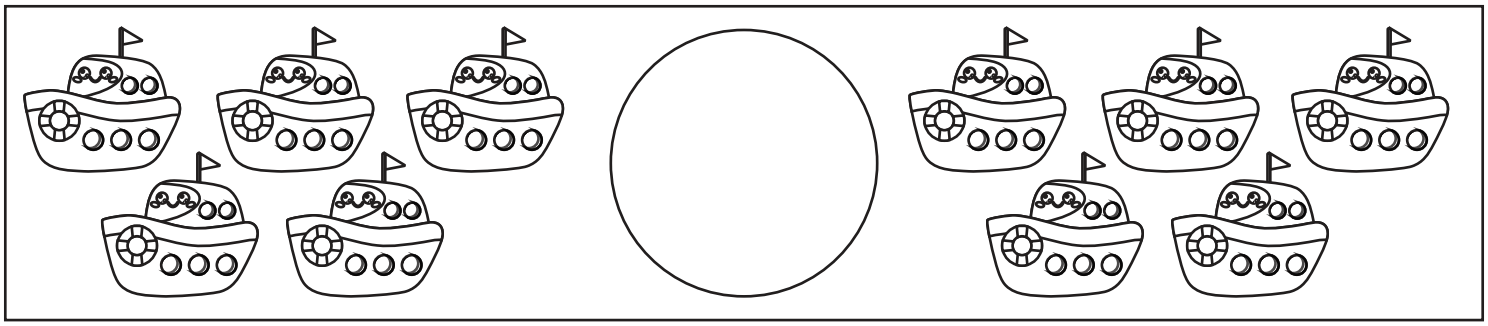

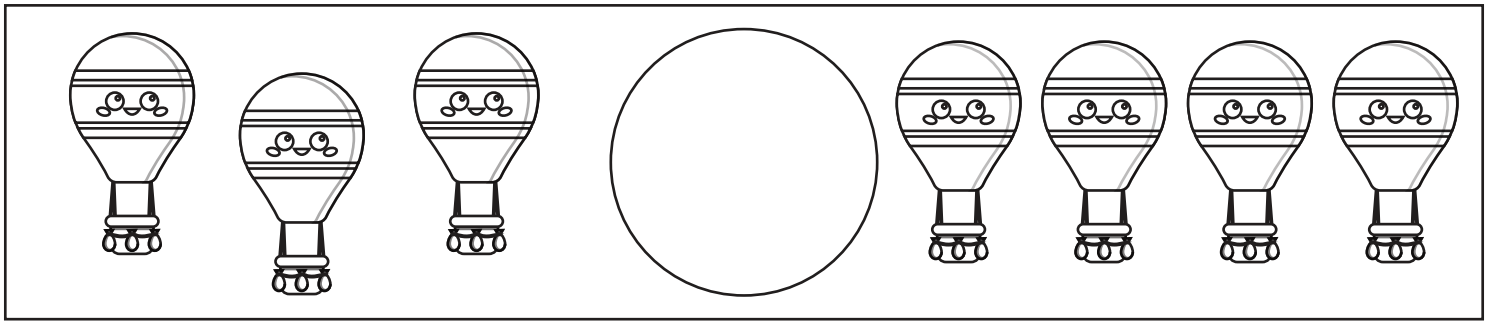

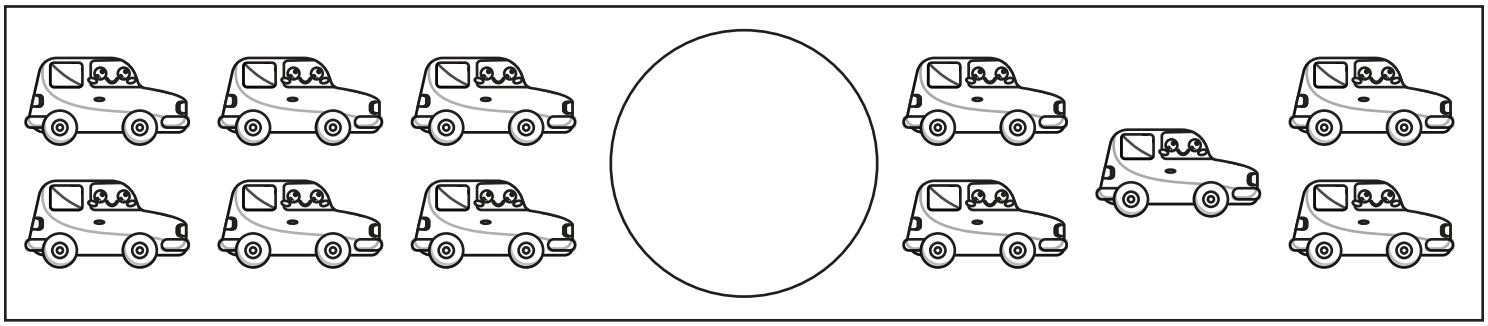

ضع علامة < أو = أو >

بالعربي
Belaraby Apps
www.belarabyapps.com